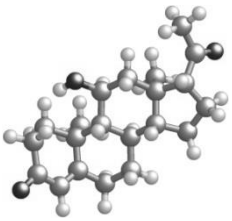

Chem!stry

Name: …… **( )**

Class: ……

Date: …… **/** …… **/** ……

Balancing Chemical Equations – Foundation

- Balance the following chemical equations by writing a whole number – 2, 3, 4 *et cetera* – in the boxes ☐ provided. The first question has already been completed as an example.

a) [2] Mg + O_2 → [2] MgO

b) Ca + [ ] HC*l* → CaC*l*$_2$ + H_2

c) CH_4 + [ ] O_2 → CO_2 + [ ] H_2O

d) [ ] A*l* + [ ] C*l*$_2$ → [ ] A*l*C*l*$_3$

e) [ ] H_2O_2 → [ ] H_2O + O_2

f) N_2 + [ ] H_2 → [ ] NH_3

g) [ ] Na + C*l*$_2$ → [ ] NaC*l*

h) Fe_2O_3 + [ ] CO → [ ] Fe + [ ] CO_2

i) [ ] A*l* + [ ] O_2 → [ ] A*l*$_2$O$_3$

j) $Cu(NO_3)_2$ + [ ] NaOH → $Cu(OH)_2$ + [ ] $NaNO_3$

k) [ ] $Pb(NO_3)_2$ → [ ] PbO + [ ] NO_2 + O_2

l) C_2H_4 + [ ] O_2 → [ ] CO_2 + [ ] H_2O

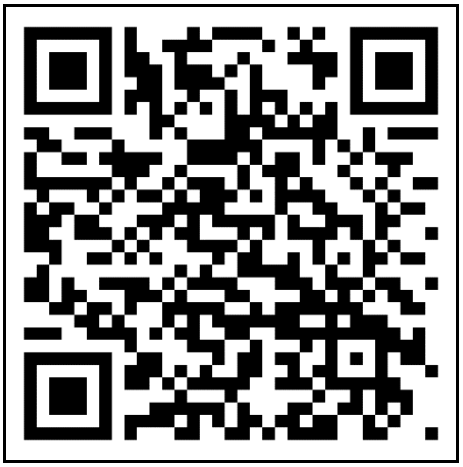

- Scan the QR code below for the answers to this assignment.

http://www.chemist.sg/formulae_equations/balance_equ_1_ans.pdf